Lesson #2

Working On It

Make an isometric sketch of the following 3D figures.

a)

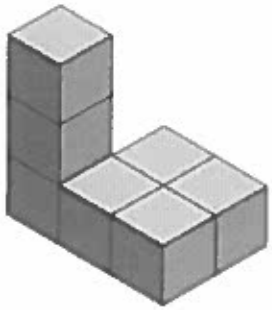

b)

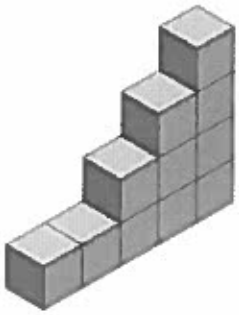

c)

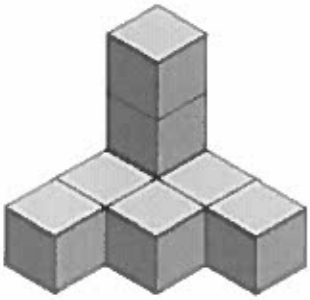

d)

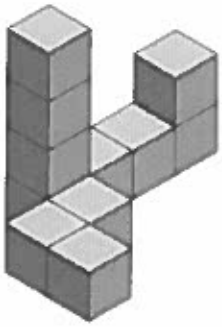

e)

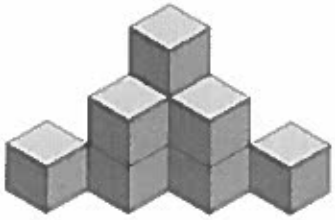

f)

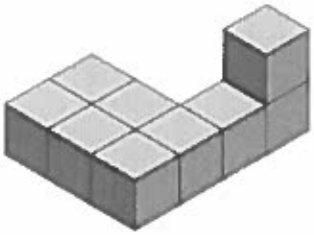

g)

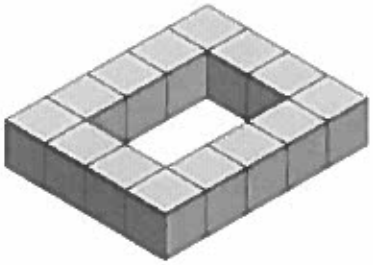

h)

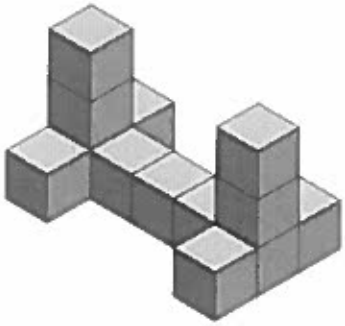

i) Create your own!